Name _____ Date _____

1. Round to the nearest ten. Use the number line to model your thinking.

a. 43 ≈ _____ 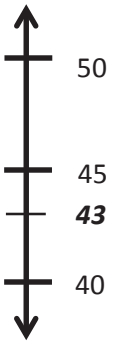	b. 48 ≈ _____ 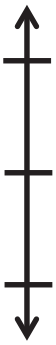
c. 73 ≈ _____ 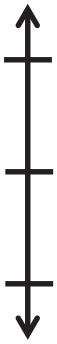	d. 173 ≈ _____ 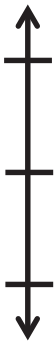
e. 189 ≈ _____ 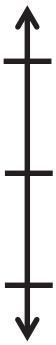	f. 194 ≈ _____ 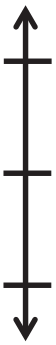

This work is derived from Eureka Math ™ and licensed by Great Minds. ©2015 Great Minds. eureka-math.org
G3-M2-SE-1.3.0-05.2015

2. Round the weight of each item to the nearest 10 grams. Draw number lines to model your thinking.

Item	Number Line	Round to the nearest 10 grams
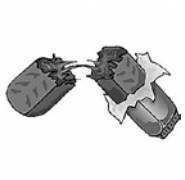 **Cereal bar: 45 grams**		
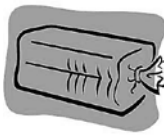 **Loaf of bread: 673 grams**		

3. The Garden Club plants rows of carrots in the garden. One seed packet weighs 28 grams. Round the total weight of 2 seed packets to the nearest 10 grams. Model your thinking using a number line.

This work is derived from Eureka Math ™ and licensed by Great Minds. ©2015 Great Minds. eureka-math.org
G3-M2-SE-1.3.0-05.2015