Name _____ Date _____

1. Match the number sentence to the picture or to the number bond.

a.

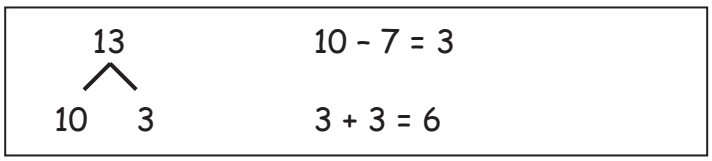

13 – 7 = _____

b.

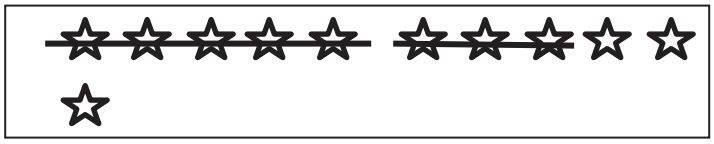

16 – 8 = _____

c.

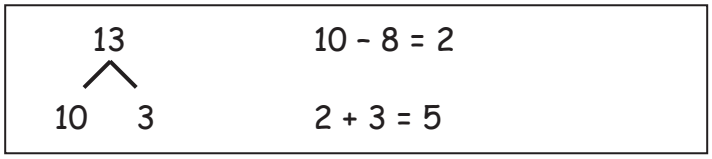

11 – 8 = _____

d.

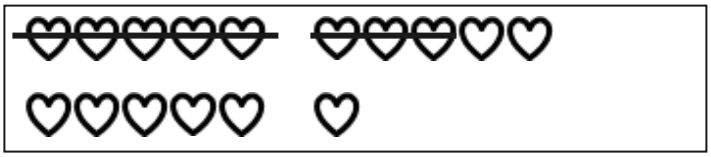

13 – 8 = _____

2. Show how you would solve 14 – 8, either with a number bond or a drawing.

Circle 10. Then subtract.

3.

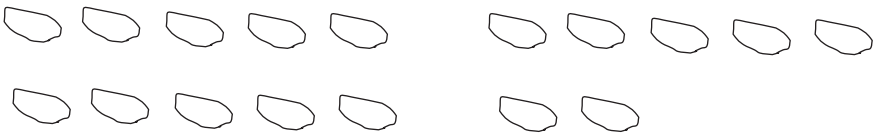

Milo has 17 rocks. He throws 8 of them into a pond. How many does he have left?

Milo has _____ rocks left.

This work is derived from Eureka Math ™ and licensed by Great Minds. ©2015 Great Minds. eureka-math.org
G1-M2-SE-1.3.0-05.2015

Draw and circle 10. Then subtract.

4. Lucy has $12. She spends $8. How much money does she have now?

Lucy has $_____ now.

Draw and circle 10, or use a number bond to break apart the teen number and subtract.

5. Sean has 15 dinosaurs. He gives 8 to his sister. How many dinosaurs does he keep?

Sean keeps _____ dinosaurs.

6.

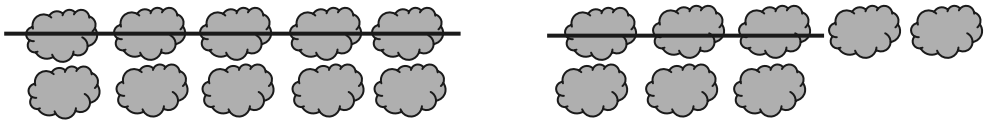

Use the picture to fill in the math story. Show a number sentence.

Olivia saw _____ clouds in the sky. _____ clouds went away. How many clouds are left?

Try it! Can you show how to solve this problem with a number bond?

This work is derived from Eureka Math ™ and licensed by Great Minds. ©2015 Great Minds. eureka-math.org
G1-M2-SE-1.3.0-05.2015