Name _____ Date _____

1. Write a repeated addition equation to show the number of objects in each group. Then, find the total.

a. 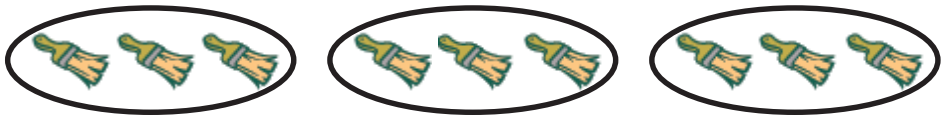

_____ + _____ + _____ = _____

3 groups of _____ = _____

b. 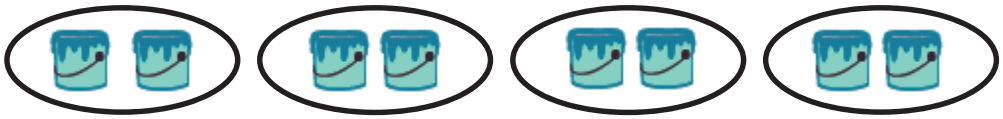

_____ + _____ + _____ + _____ = _____

4 groups of _____ = _____

2.

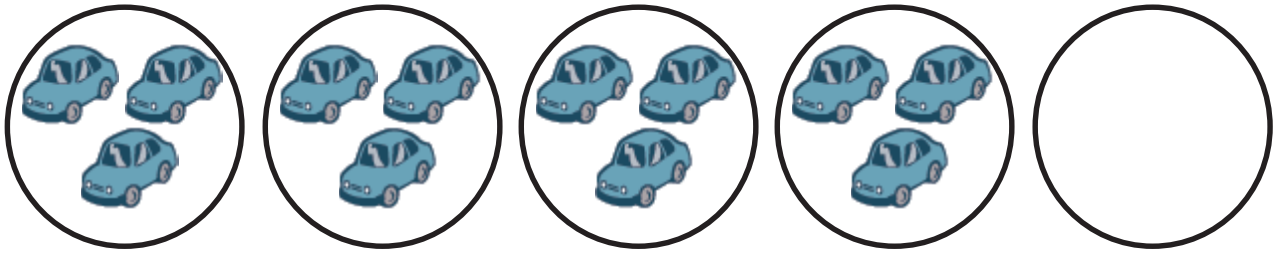

Draw 1 more equal group.

_____ + _____ + _____ + _____ + _____ = _____

5 groups of _____ = _____

©2015 Great Minds. eureka-math.org
G2-M6-SE-1.3.0-06.2015

3.

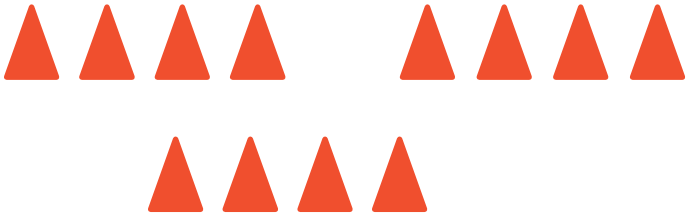

Draw 1 more group of four. Then, write a repeated addition equation to match.

_____ + _____ + _____ + _____ = _____

_____ groups of 4 = _____

4.

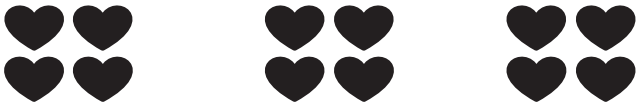

Draw 2 more equal groups. Then, write a repeated addition equation to match.

_____ + _____ + _____ + _____ + _____ = _____

_____ groups of 4 = _____

5. Draw 4 groups of 3 circles. Then, write a repeated addition equation to match.

©2015 Great Minds. eureka-math.org
G2-M6-SE-1.3.0-06.2015