Name _____ Date _____

1.

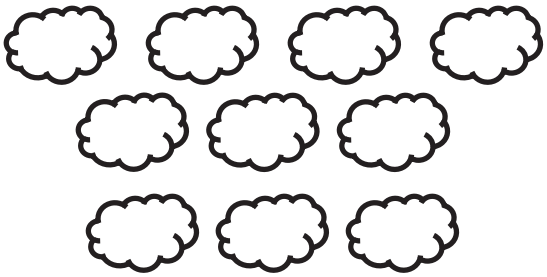

Circle groups of five. Then, draw the clouds into two equal rows.

2.

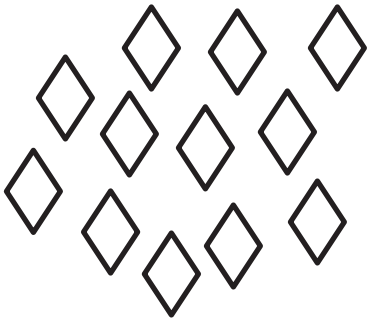

Circle groups of four. Redraw the groups of four as rows and then as columns.

3.

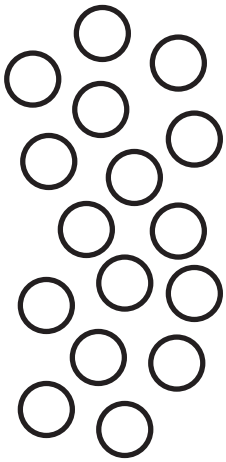

Circle groups of four. Redraw the groups of four as rows and then as columns.

©2015 Great Minds. eureka-math.org
G2-M 6-SE-1.3.0 -06.2015

4. Count the objects in the arrays from left to right by rows and by columns. As you count, circle the rows and then the columns.

a. 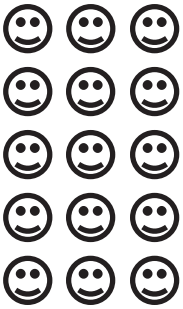

b. 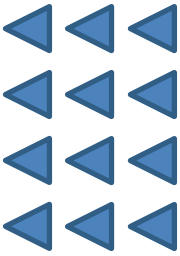

5. Redraw the smiley faces and triangles in Problem 4 as columns of three.

6. Draw an array with 20 triangles.

7. Show a different array with 20 triangles.

©2015 Great Minds. eureka-math.org
G2-M6-SE-1.3.0-06.2015