Name _____ Date _____

Count or add to find the total value of each group of coins.
Write the value using the ¢ or $ symbol.

1.	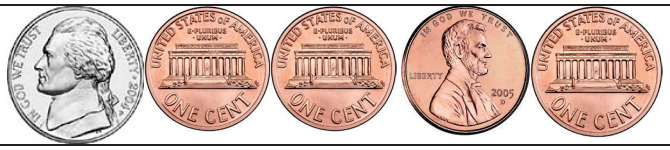	_____
2.	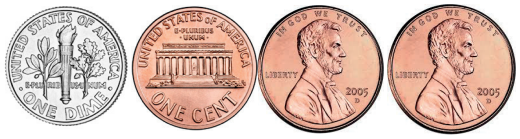	_____
3.	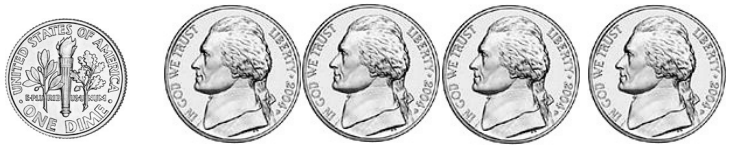	_____
4.	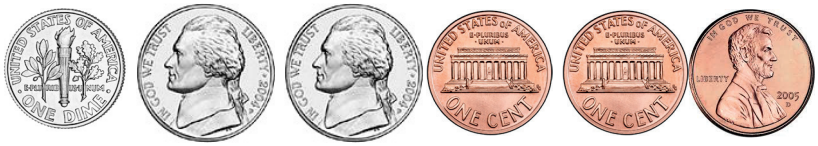	_____
5.	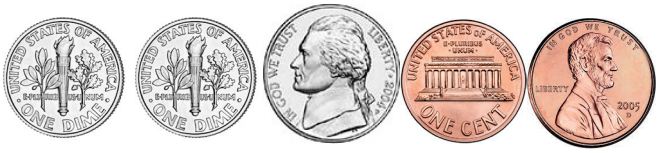	_____
6.	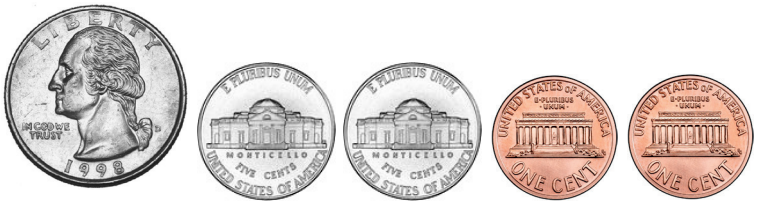	_____
7.	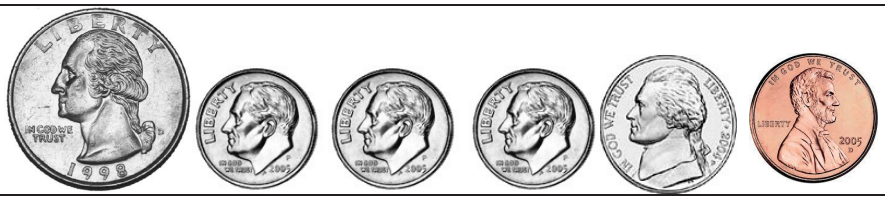	_____

©2015 Great Minds. eureka-math.org
G2-M7-SE-1.3.0-09.2015

8.

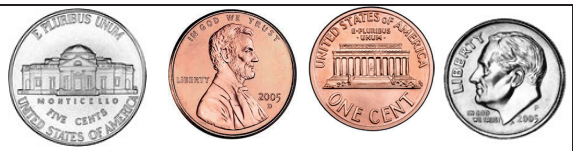

_____

9.

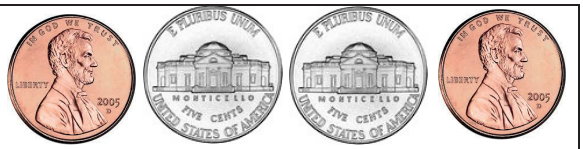

_____

10.

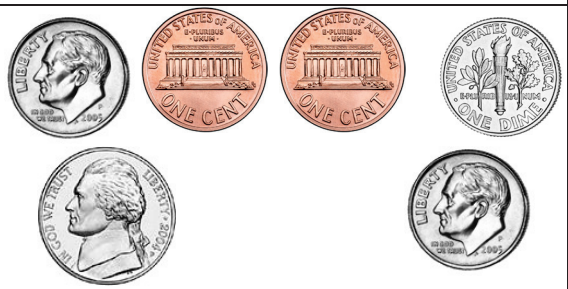

_____

11.

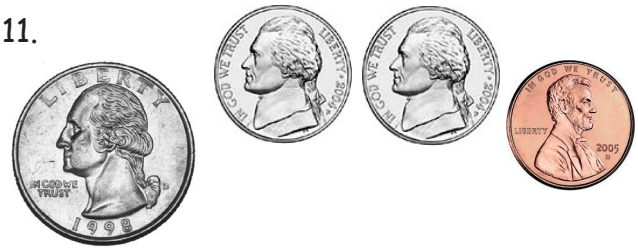

_____

12.

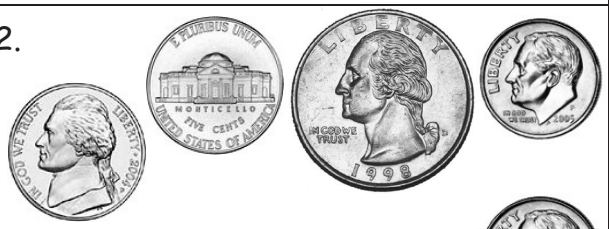

_____

13.

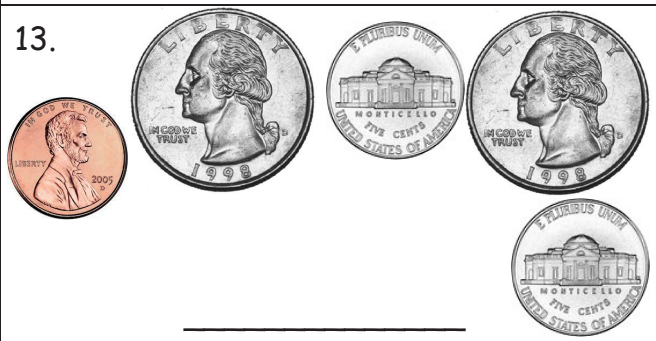

_____

14.

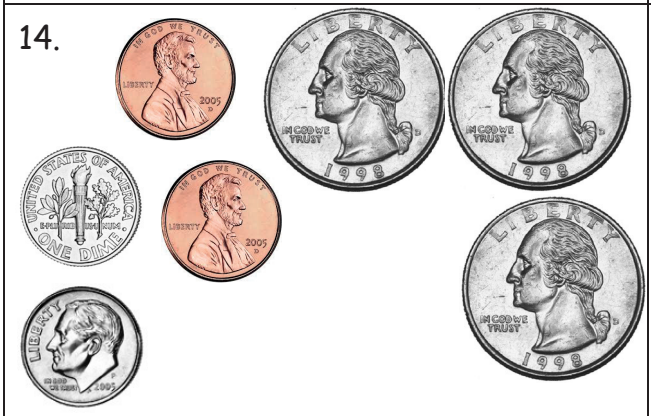

_____

15.

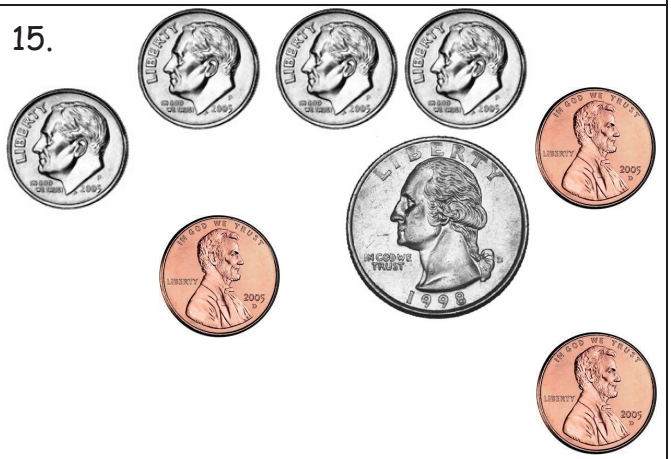

_____

©2015 Great Minds. eureka-math.org
G2-M7-SE-1.3.0-09.2015