Name _____ Date _____

Find the value of the point on each part of the meter strip marked by a letter.
For each number line, one unit is the distance from one hash mark to the next.

1.

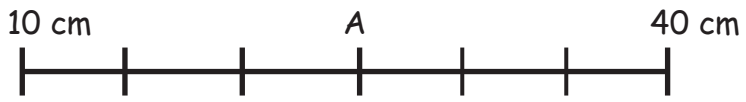

Each unit has a length of _____ centimeters.

A = _____

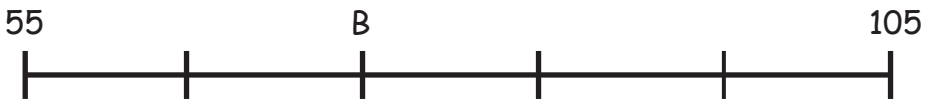

Each unit has a length of _____ centimeters.

B = _____

2.

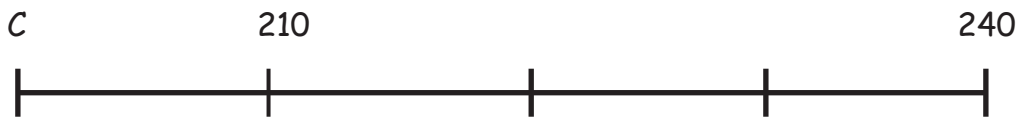

Each unit has a length of _____ centimeters.

C = _____

©2015 Great Minds. eureka-math.org
G2-M7-SE-1.3.0-09.2015

3.

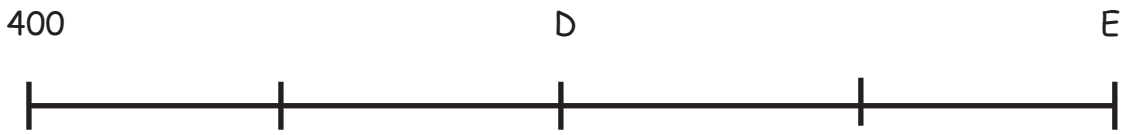

Each hash mark represents 5 more on the number line.

What is the difference between D and E? _____.

D = _____

E = _____

4.

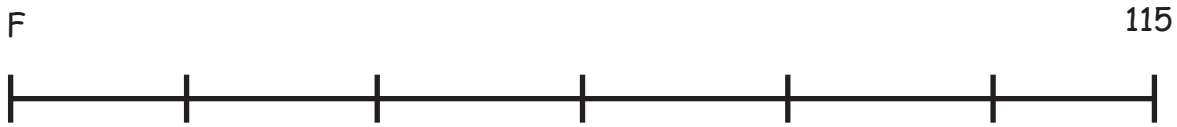

Each hash mark represents 10 more on the number line.

What is the difference between the two endpoints? _____.

F = _____

5.

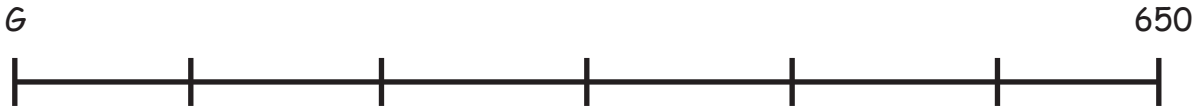

Each hash mark represents 10 more on the number line.

What is the difference between the two endpoints? _____.

G = _____

©2015 Great Minds. eureka-math.org
G2-M7-SE-1.3.0-09.2015