Name _____ Date _____

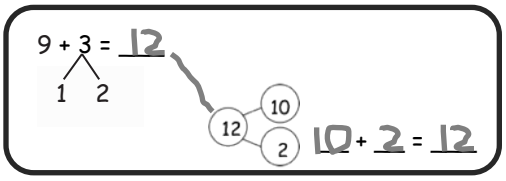

Solve. Match the number sentence to the ten-plus number bond that helped you solve the problem. Write the ten-plus number sentence.

1.

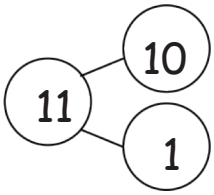

8 + 6 = ____

____ + ____ = _____

2.

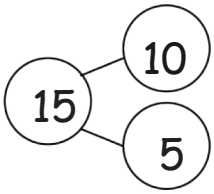

7 + 5 = ____

____ + ____ = _____

3.

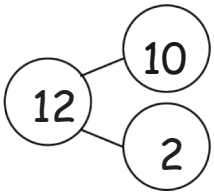

5 + 8 = ____

____ + ____ = _____

4.

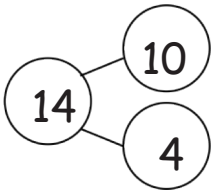

4 + 7 = ____

____ + ____ = _____

5.

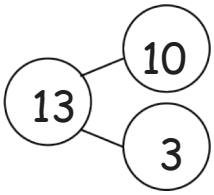

6 + 9 = ____

____ + ____ = _____

This work is derived from Eureka Math ™ and licensed by Great Minds. ©2015 Great Minds. eureka-math.org
G1-M2-SE-1.3.0-05.2015

Complete the number sentences so they equal the given number bond.

6.

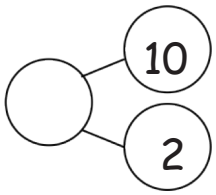

9 + ____ = 12

8 + ____ = 12

7 + ____ = 12

7.

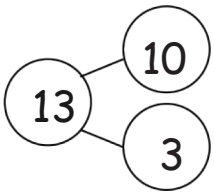

9 + ____ = 13

8 + ____ = 13

7 + ____ = 13

8.

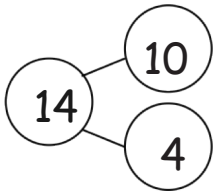

9 + ____ = 14

8 + ____ = 14

7 + ____ = 14

9.

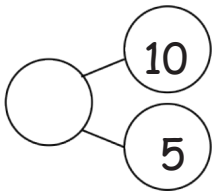

15 = 9 + ____

____ = 8 + ____

____ = 7 + ____

10.

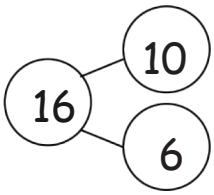

16 = 9 + ____

____ = 8 + ____

7 + ____ = ____

11.

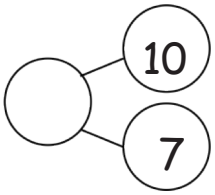

____ = 9 + 8

____ = 8 + ____

____ = 7 + ____

This work is derived from Eureka Math ™ and licensed by Great Minds. ©2015 Great Minds. eureka-math.org
G1-M2-SE-1.3.0-05.2015