Name _____ Date _____

1. The string that measures the path from the garden to the tree is longer than the path between the tree and the flowers. Circle the shorter path.

the garden to the tree

the tree to the flowers

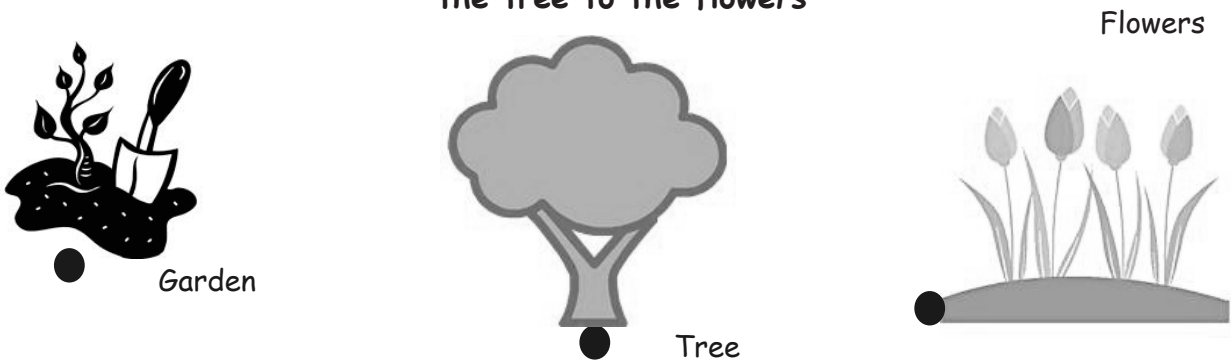

Use the picture to answer the questions about the rectangles.

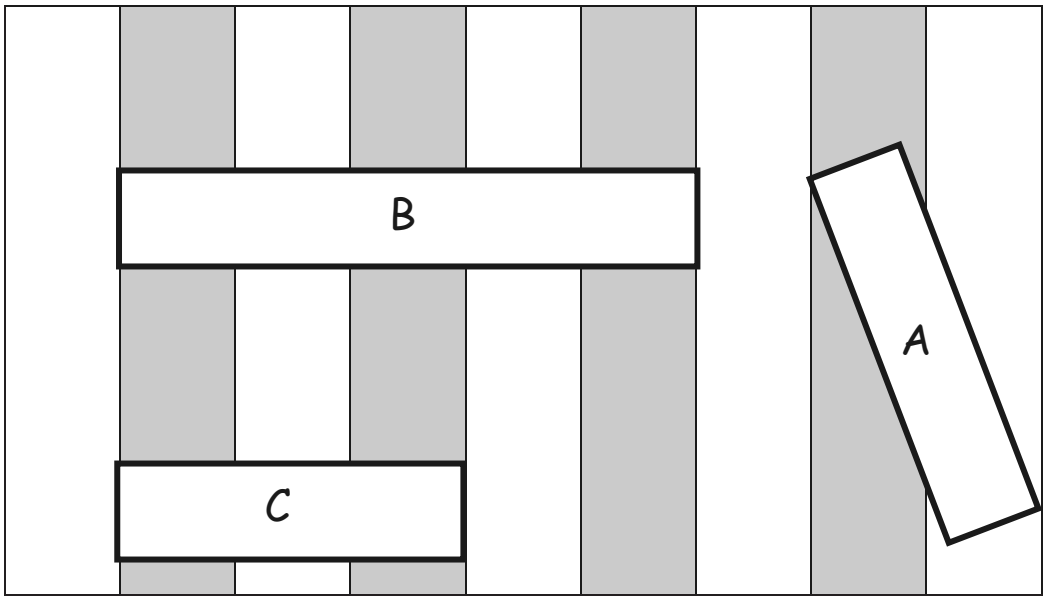

2. Which is the longest rectangle? _____

3. If Rectangle A is longer than Rectangle C, the shortest rectangle is

_____.

This work is derived from Eureka Math ™ and licensed by Great Minds. ©2015 Great Minds. eureka-math.org
G1-M3-B2-v1.3.0_05/11/15

4. Order the rectangles from shortest to longest.

_____ _____ _____

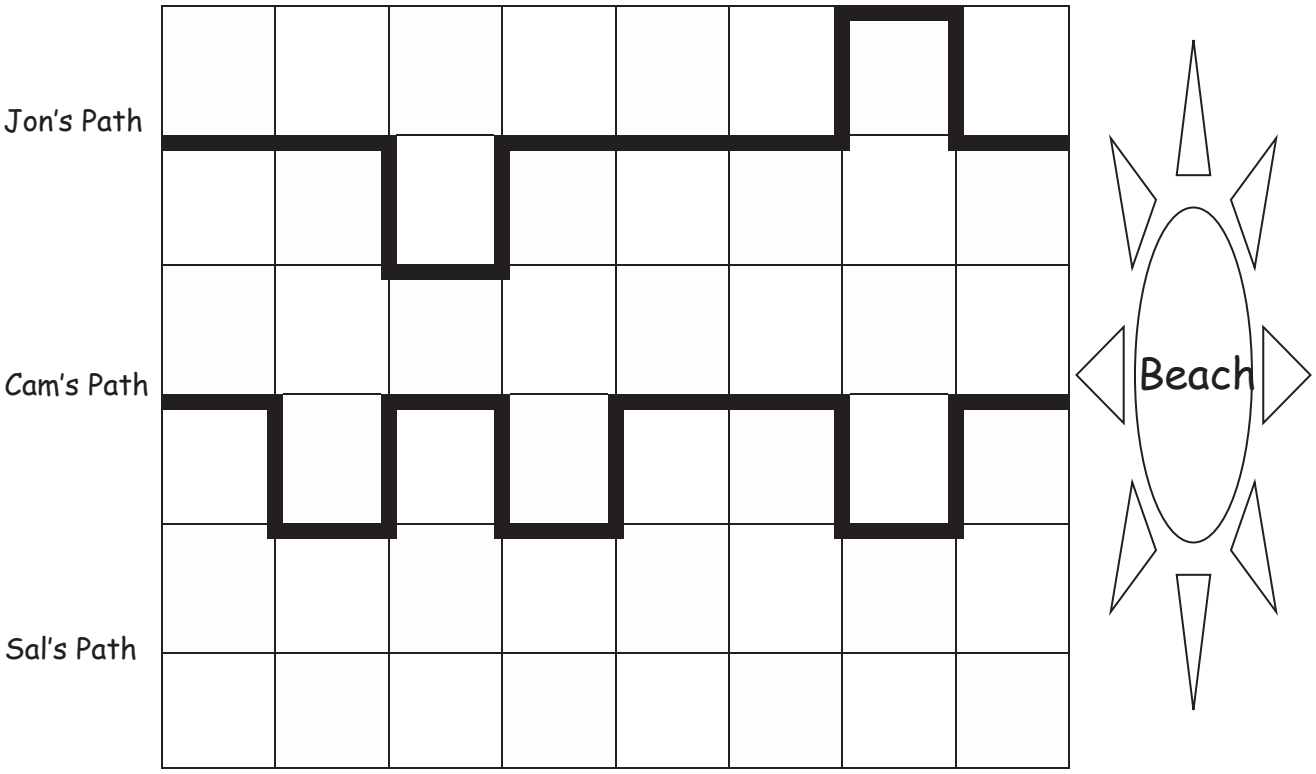

Use the picture to answer the questions about the children's paths to the beach.

5. How long is Jon's path to the beach? _____ blocks

6. How long is Cam's path to the beach? _____ blocks

7. Jon's path is longer than Sal's path. Draw Sal's path.

This work is derived from Eureka Math ™ and licensed by Great Minds. ©2015 Great Minds. eureka-math.org
G1-M3-B2-v1.3.0_05/11/15

Circle the correct word to make the statement true.

8. Cam's path is **longer/shorter** than Sal's path.

9. Who took the shortest path to the beach? _____

10. Order the paths from shortest to longest.

_____ _____ _____

This work is derived from Eureka Math ™ and licensed by Great Minds. ©2015 Great Minds. eureka-math.org
G1-M3-B2-v1.3.0_05/11/15