Name _____ Date _____

Circle groups of 10. Write the number to show the total amount of objects.

1.

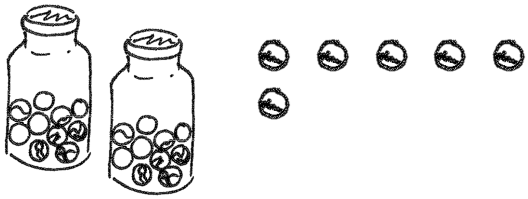

There are _____ marbles.

2.

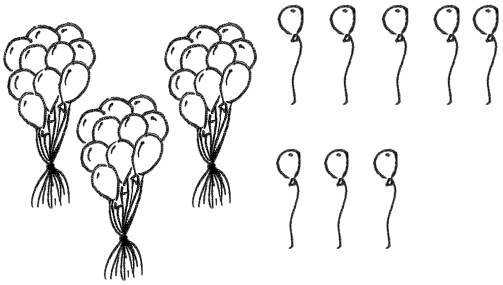

There are _____ balloons.

3.

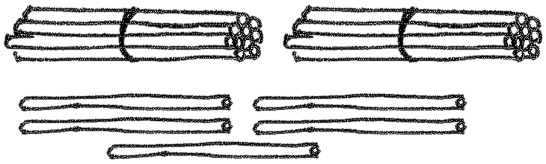

There are _____ straws.

4.

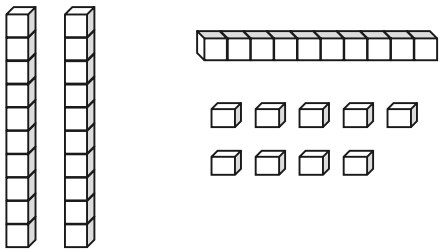

There are _____ cubes.

Make a number bond to show tens and ones. Circle tens to help. Write the number to show the total amount of objects.

5.

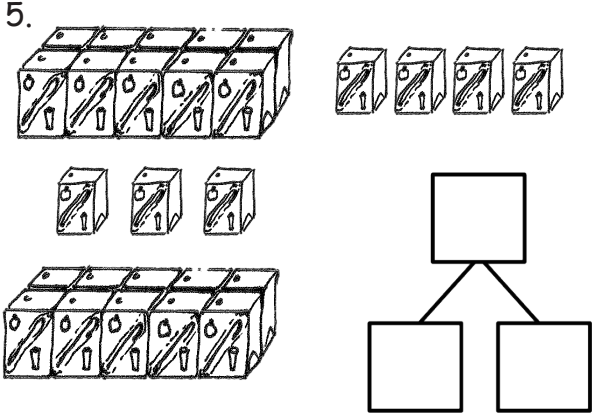

There are _____ juice boxes.

6.

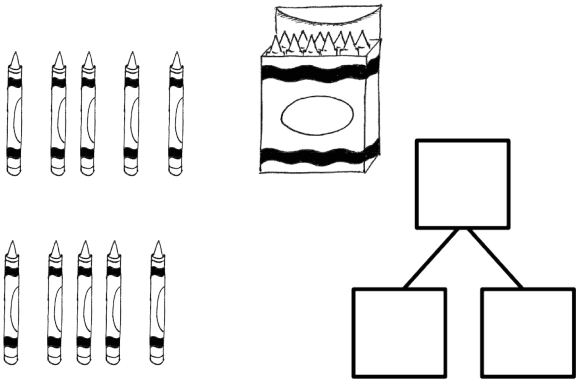

There are _____ crayons.

This work is derived from Eureka Math ™ and licensed by Great Minds. ©2015 Great Minds. eureka-math.org
G1-M4-SE-1.3.0-05.2015

Make a number bond to show tens and ones. Circle tens to help. Write the number to show the total amount of objects.

7.

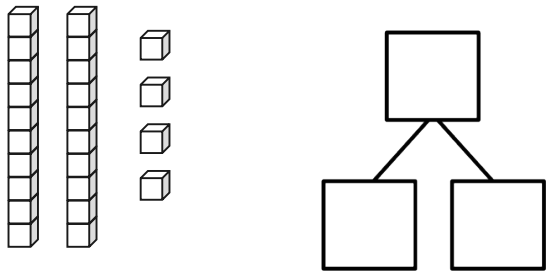

There are _____ cubes.

8.

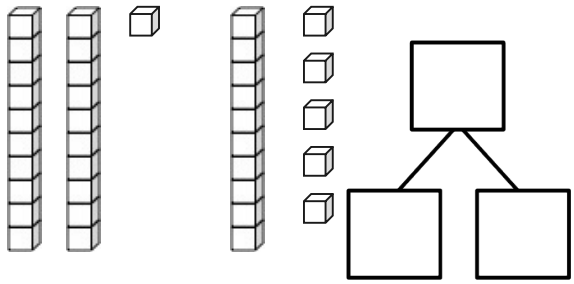

There are _____ cubes.

9.

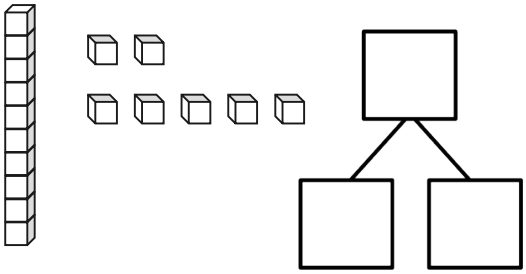

There are _____ cubes.

10.

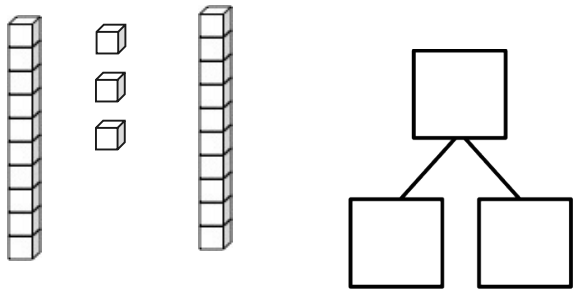

There are _____ cubes.

Make or complete a math drawing to show tens and ones. Complete the number bonds.

11.

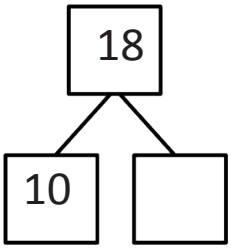

12.

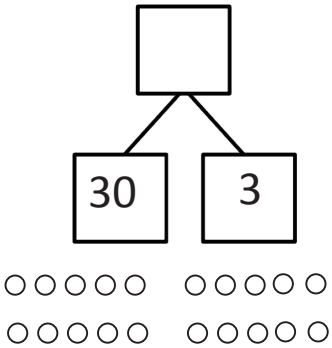

This work is derived from Eureka Math ™ and licensed by Great Minds. ©2015 Great Minds. eureka-math.org
G1-M4-SE-1.3.0-05.2015