Name _____ Date _____

Draw quick tens and ones to show the number. Then, draw 1 more or 10 more.

1. 1 more than 38 is _____.	2. 10 more than 38 is _____.
3. 1 more than 35 is _____.	4. 10 more than 35 is _____.

Draw quick tens and ones to show the number. Cross off (x) to show 1 less or 10 less.

5. 10 less than 23 is _____.	6. 1 less than 23 is _____.
7. 10 less than 31 is _____.	8. 1 less than 31 is _____.

© 2014 Common Core, Inc. All rights reserved. commoncore.org

Match the words to the picture that shows the right amount.

9.

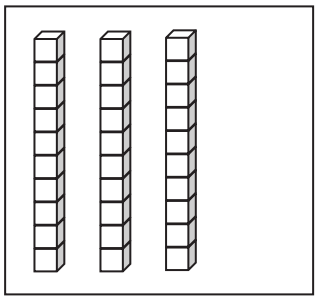

- 1 less than 30.

10.

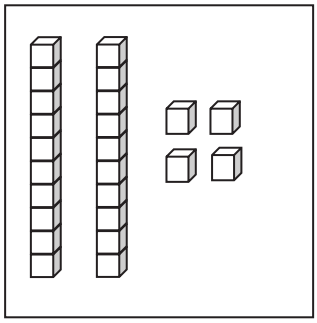

- 1 more than 23 is 24.

11.

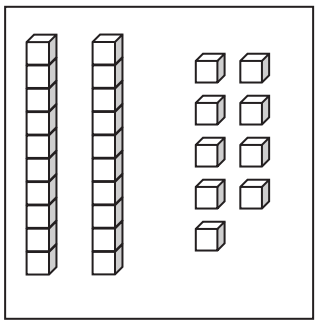

- 10 less than 36.

12.

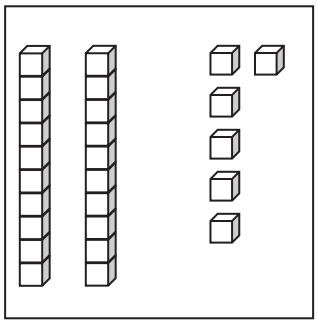

- 10 more than 20.

© 2014 Common Core, Inc. All rights reserved. commoncore.org