Name _____ Date _____

Use the symbols to compare the numbers. Fill in the blank with <, >, or = to make a true number sentence. Complete the number sentence with a phrase from the word bank.

40 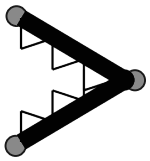 20

40 > 20

40 is greater than 20.

18 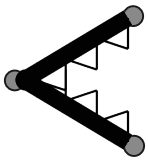 20

18 < 20

18 is less than 20.

Word Bank

is greater than

is less than

is equal to

a. 17 ◯ 13

17 _____ 13

b. 23 ◯ 33

23 _____ 33

c. 36 ◯ 36

36 _____ 36

d. 25 ◯ 32

25 _____ 32

e. 38 ◯ 28

38 _____ 28

f. 32 ◯ 23

32 _____ 23

This work is derived from Eureka Math ™ and licensed by Great Minds. ©2015 Great Minds. eureka-math.org
G1-M4-SE-1.3.0-05.2015

g. 1 ten 5 ones ◯ 14

1 ten 5 ones _____ 14

h. 3 tens ◯ 30

3 tens _____ 30

i. 29 ◯ 2 tens 7 ones

29 _____ 2 tens 7 ones

j. 19 ◯ 2 tens 3 ones

19 _____ 2 tens 3 ones

k. 3 tens 1 one ◯ 13

3 tens 1 one _____ 13

l. 35 ◯ 3 tens 5 ones

35 _____ 3 tens 5 ones

m. 2 tens 3 ones ◯ 32

2 tens 3 ones _____ 32

n. 3 tens ◯ 36

3 tens _____ 36

o. 29 ◯ 3 tens 9 ones

29 _____ 3 tens 9 ones

p. 4 tens ◯ 39

4 tens _____ 39

This work is derived from Eureka Math ™ and licensed by Great Minds. ©2015 Great Minds. eureka-math.org
G1-M4-SE-1.3.0-05.2015